Monday 22nd February – Maths Challenge – What is Area?

Teddy and Eva are measuring the area of the same rectangle.

Teddy uses circles to find the area.

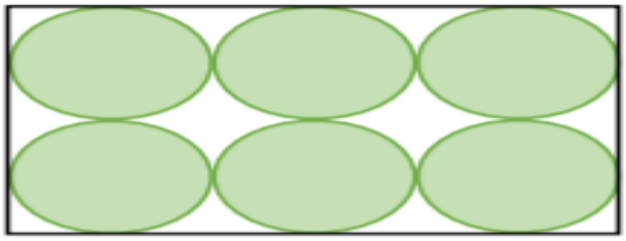

Eva uses squares to find the area.

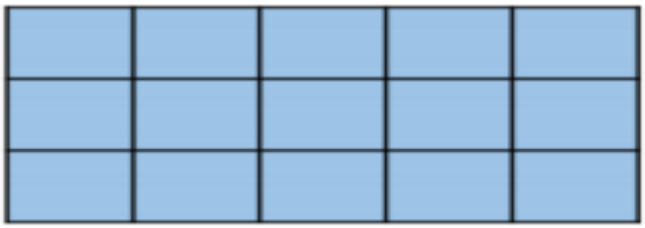

Whose method do you think is more reliable?
Explain why.

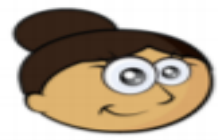

Two children have measured the top of their desk. They used different sized squares.

Dora

The area of the table top is 6 squares.

The area of the table top is 9 squares.

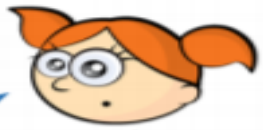

Alex

Who used the largest squares?
How do you know?